Geometry Online! Name _____

PRACTICE – Equation of Circles – G.12 Date _____Period _____

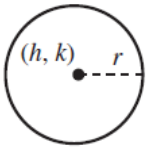

An equation for a circle with center at (h,k) and a radius of r units is

$$(x-h)^2+(y-k)^2=r^2$$

Write an equation for each circle:

1. **center at (0,0) , r = 8**
2. **center at (0,-4) , r = 4**
3. **center at (-2,-6) , r = 1**
4. **center at (3,-1) , r = 16**
5. **center at (2,-3) , r = $\sqrt{3}$**
6. **center at origin , d = 6**

Identify the center and radius of each, then graph.

7)

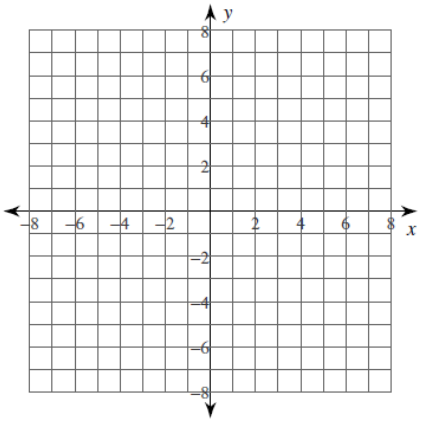

$(x-1)^2+(y+3)^2=4$

8)

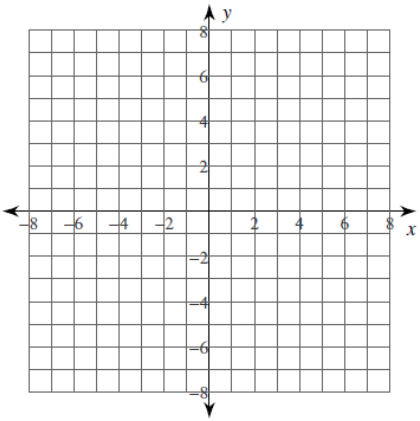

$(x-2)^2+(y+1)^2=16$

9)

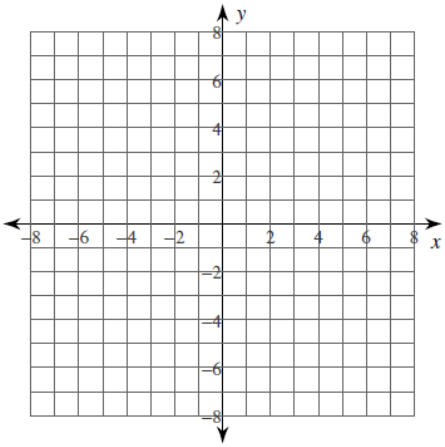

$(x-1)^2+(y+4)^2=9$

10)

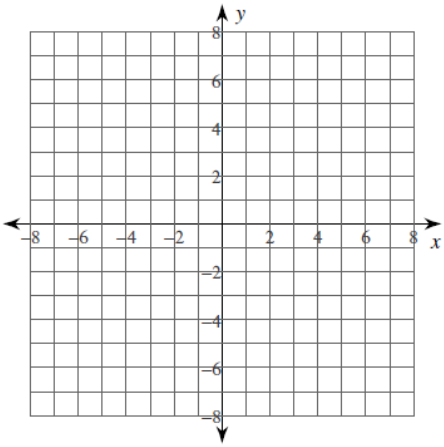

$x^2+(y-3)^2=14$

11. Find the center and radius of a circle with equation $x^2 + (y-2)^2 = 25$

12. Find the center and radius of a circle with equation $(x+4)^2 + (y+1)^2 = 4$

13. The endpoints of a diameter of a circle are (11,13) and (8,17). Write the equation of the circle.

14. A circle is centered at (-2,3) and contains point (5,9). Write the equation for the circle.

15. The endpoints of a diameter of a circle are (5,-7) and (-2,4). Write the equation of the circle.

16. A circle is centered at (0,1/2) with radius 8. Write the equation for the circle.

17. A circle is centered at (10,-14) and Tangent to line $x = 13$. Write the equation for the circle.

18. A circle is centered at (0,13) and contains Area = 25π. Write the equation for the circle.