Exercises

1)

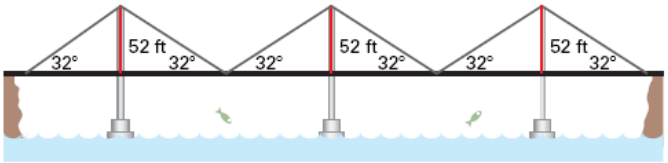

Use the diagram below to find the distance across the suspension bridge.

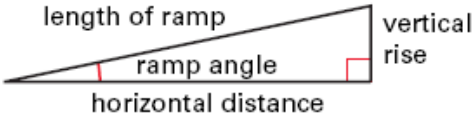

In Exercises 2 and 3, use the following information

Ramps The Uniform Federal Accessibility Standards specify that the ramp angle used for a wheelchair ramp must be less than or equal to 4.78°.

2) The length of one ramp is 16 feet. The vertical rise is 14 inches. Estimate the ramp's horizontal distance and its ramp angle. Does this ram meet the Uniform Federal Accessibility Standards?

3) You want to build a ramp with a vertical rise of 6 inches. You want to minimize the horizontal distance taken up by the ramp but still meet the Uniform Federal Accessibility Standards. Draw a sketch showing the approximate dimensions of your ramp.

4)

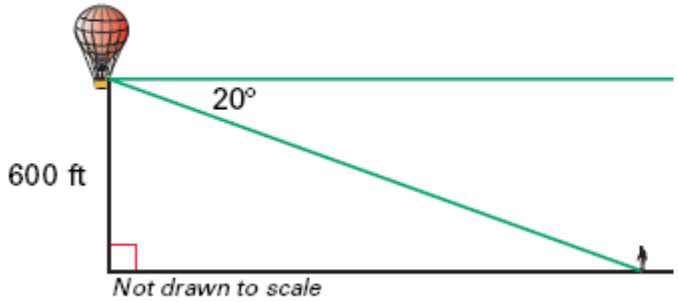

You are in a hot air balloon that is 600 feet above the ground where you can see your friend. If the angle from your line of sight to your friend is 20°, how far is he from the point on the ground below the hot air balloon?

5)

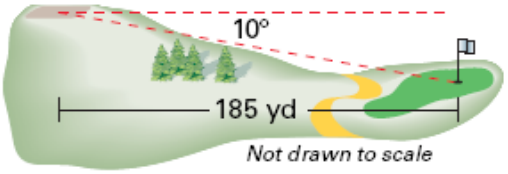

The angle from the tee box to the green is 10° on a par 3, 185 yard hole as shown. How much higher is the tee box than the green? Round to the nearest yard.

6)

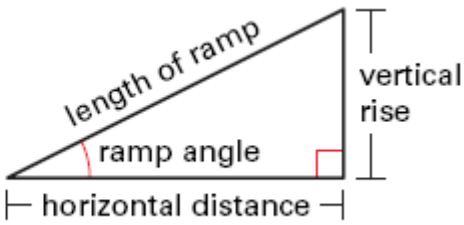

You are designing a ramp where the horizontal distance is twice the vertical rise. What will be the ramp angle to the nearest tenth of a degree?

7)

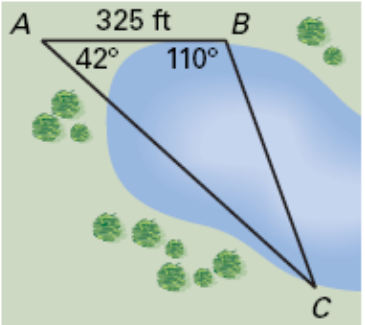

A surveyor needs to find the distance BC across a lake as part of a project to build a bridge. The distance from point A to point B is 325 feet. The measurement of angle A is 42° and the measurement of angel B is 110°. What is the distance BC across the lake to the nearest foot?

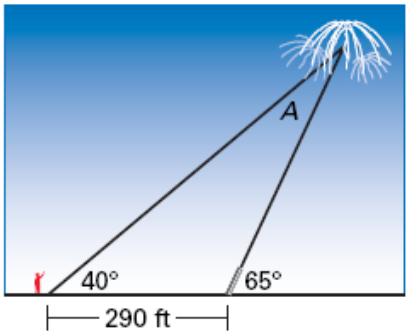

Use the following information to answer questions 8 through 10

You are watching a fireworks display where you are standing 290 feet behind the launch pad. The launch tubes are aimed directly away from you at an angle of 65° with the ground. The angle for you to see the fireworks is 40°.

8) To the nearest foot, what is the horizontal distance from the launch pad to the point where the fireworks explode?

9) To the nearest foot, what is the height of the fireworks when they explode?

10) What is the measure of angle A?

11) A tree casts a shadow 21 m long. The angle of elevation of the sun is 51°. What is the height of the tree?

12) You are flying a kite and have let out 80 m of string. The kite's angle of elevation with the ground is 40°. If the string is stretched straight, how high is the kite above the ground?

13) An airplane climbs at an angle of 18° with the ground. Find the ground distance the plane travels as it moves 2500 m through the air. Give your answer to the nearest 100 m.